Barack Obama Elementary School

Grade 2 Holiday Packet

Ms. Acosta, Ms. Edwards, Ms. Palacios, Ms. Shagi, and Ms. Winkler

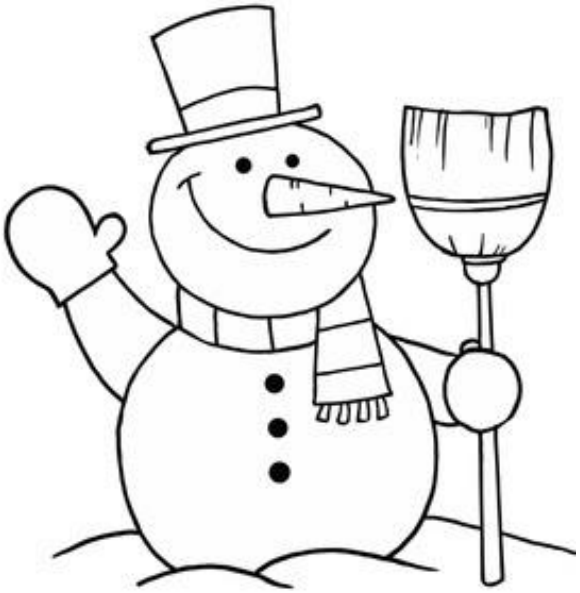

Student's Name: _____

Parent Signature: _____

Due: Monday January 3, 2022

Name: _____ **Date:** _____

Frosty the Snowman

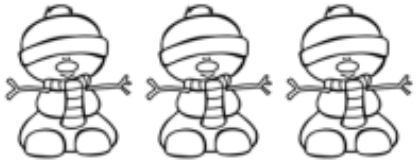

Read the passage **3 times** and **fill in** a **shape** each time.

Frosty the Snowman is a jolly, happy soul. He has two eyes made of coal and a button nose. The kids made Frosty out of snow. When they put his top hat on, he comes to life! Frosty likes to dance around with his friends.

Illustrate the Story

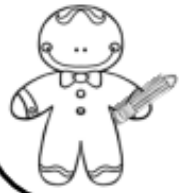

Draw a **picture** to **show** the **meaning** of the story.

Complete the Activity

Highlight 4 verbs and **write them** below.

1. _____
2. _____
3. _____
4. _____

Answer the Questions

Read the **questions** and **answer them** using **complete sentences**.

1. What are Frosty's eyes made out of?

_____

2. What does Frosty like to do?

_____

Name: _____ Date: _____

Our Gingerbread House

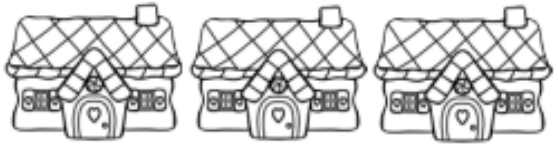

Read the passage **3 times** and **fill in** a **shape** each time.

Elijah and his dad are making a gingerbread house. They use graham crackers for the walls and roof. They use lots of icing to make them stick together. Elijah loves to decorate the house with candy!

Make a Connection

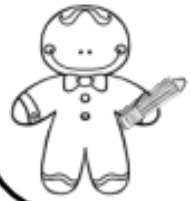

Draw a **picture** to **show** your **connection** to the story.

Answer the Question

Read the **questions** and **check off** the correct **answers**.

1. Elijah uses graham _____.

○ cookies ○ crackers ○ candy

2. Elijah loves to decorate with _____.

○ candy ○ icing ○ toys

Order the Events

Draw or **write 3 events** from the story **in order**.

1	2	3

Name: _____ **Date:** _____

Light the Menorah

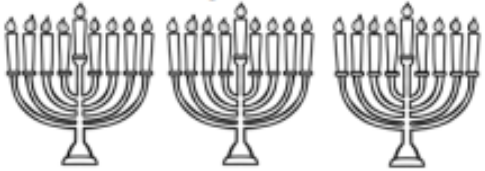

Read the passage **3 times** and **fill in** a **shape** each time.

Josiah and his family are Jewish. They celebrate an 8-day festival of lights called Hanukkah. They light a candle each day. The menorah holds the 8 candles. Josiah gets money to give to others.

Make a Connection

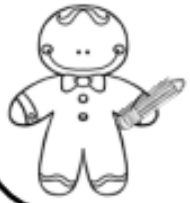

Draw a **picture** to **show** your **connection** to the story.

Answer the Question

Read the **questions** and **check off** the correct **answers**.

1. Josiah lights a candle each _____.

○ week ○ day ○ month

2. Josiah gives _____ to others.

○ food ○ gifts ○ money

Order the Events

Draw or **write 3 events** from the story **in order**.

1	2	3

Narrative Writing

Name _____

Writing Prompt

Write a personal narrative story about your best winter break ever! Describe what happened in sequence and use details to describe actions, thoughts, and feelings.

Checklist

- ☐ Recount the events.
- ☐ Include details.
- ☐ Use temporal words.
- ☐ Conclude.

Illustration

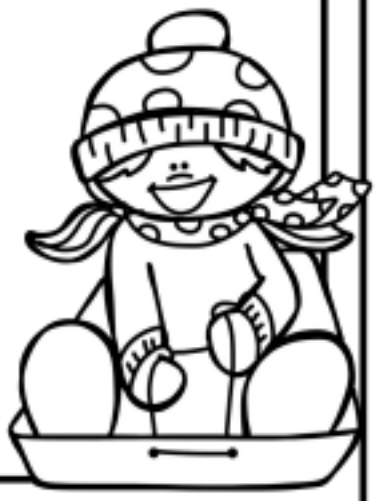

Title _____

©2015 Tandi Churchill

Name _____

Opinion Writing

Writing Prompt

Dec 28th is Pledge of Allegiance Day. What do the words in the pledge mean to you? Give reasons for your opinion and use linking words (also, another, and, but, for example, because) to connect ideas.

Checklist

- ☐ Introduce the topic.
- ☐ State an opinion.
- ☐ Give reasons.
- ☐ Conclude.

Illustration

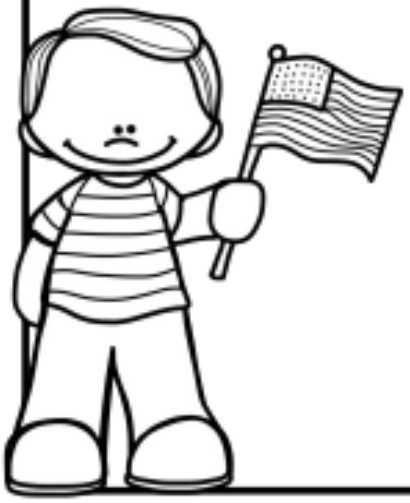

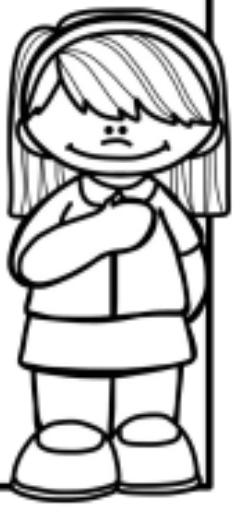

Title _____

©2015 Tandi Churchill

Name _____

Module 1

End Of Module Review

Follow the directions in each box.

Fill in the missing PART.

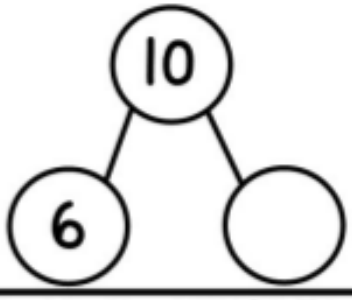

Fill in the missing PART.

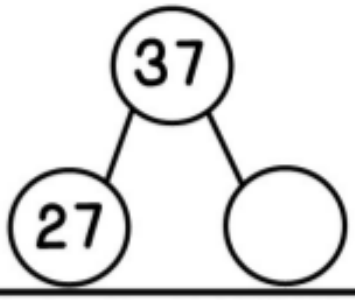

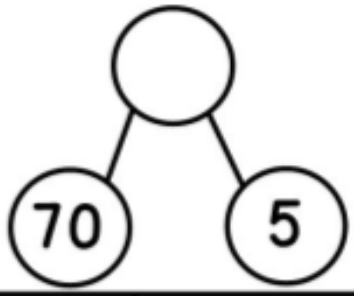

What is the WHOLE?

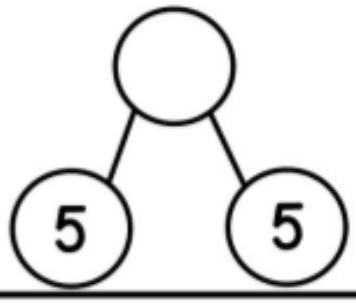

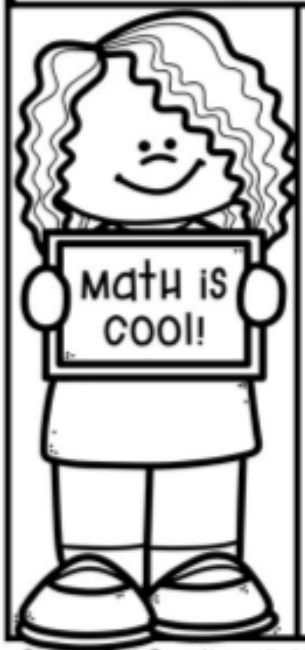

What is the WHOLE?

Solve.

4 + ___ = 10

7 + ___ = 10

2 + ___ = 10

5 + ___ = 10

3 + ___ = 10

10 - 3 = ____

10 - 6 = ____

10 - 9 = ____

10 - 7 = ____

10 - 5 = ____

Classy Gal Creations © 2020

Name _____

Module 1

End Of Module Review

Follow the directions in each box.

Make a ten to add. 29 + 5 = ____	Make a ten to add. 48 + 6 = ____
Take out a ten to subtract. 67 - 5 = ____	Take out a ten to subtract. 74 - 6 = ____

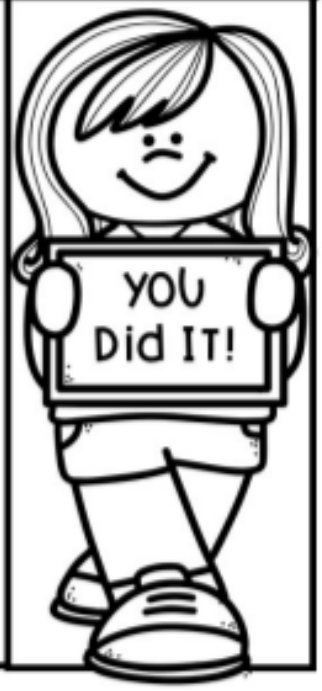

Write a number sentence and statement to answer the question below. Add a math drawing to show your work.

Emily had 15 hair bows. She gave her sister 5 hair bows. How many hair bows does Emily have now?

Classy Gal Creations © 2020

Name _____

Module 1

End Of Module Review

Follow the directions in each box.

Take out TEN.

30

Take out TEN.

22

Take out TEN.

71

Take out TEN.

16

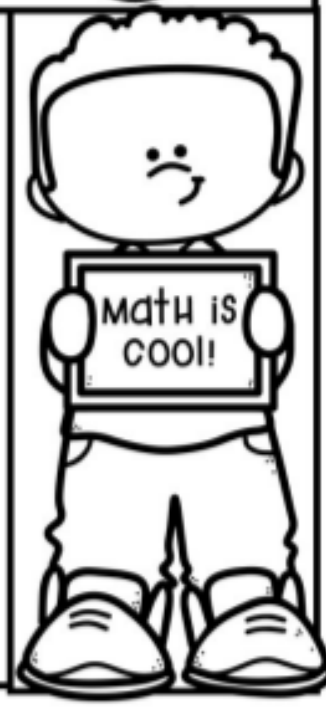

Solve.

50 + 3 = ____

40 + 6 = ____

20 + 9 = ____

80 + 7 = ____

60 + 5 = ____

22 = ___ + 2

47 = ___ + 7

63 = ___ + 3

85 = ___ + 5

36 = ___ + 6

Classy Gal Creations © 2020

Name _____ Module 2

End Of Module Review

Follow the directions in each box.

1.

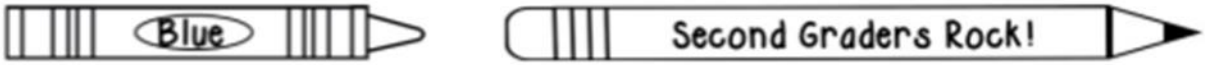

Use a centimeter ruler to find the length of the crayon and pencil.

a. How long is the crayon? _____ centimeters

b. How long is the pencil? _____ centimeters

c. Which item is longer? Circle one. pencil crayon

d. How much longer? _____ centimeters

2. Compare the length of the ribbons.

Ribbon A	20 cm
Ribbon B	14 cm
Ribbon C	30 cm

a. How much longer is Ribbon A than Ribbon B? _____

b. Ribbons A and C are _____ cm combined.

c. Which ribbon is the shortest? _____

d. How long is ribbon C?_____

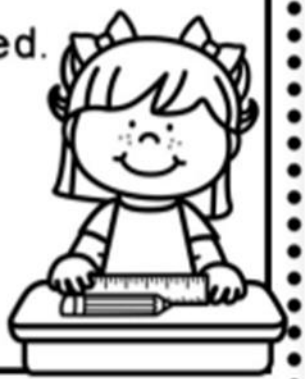

Classy Gal Creations © 2020

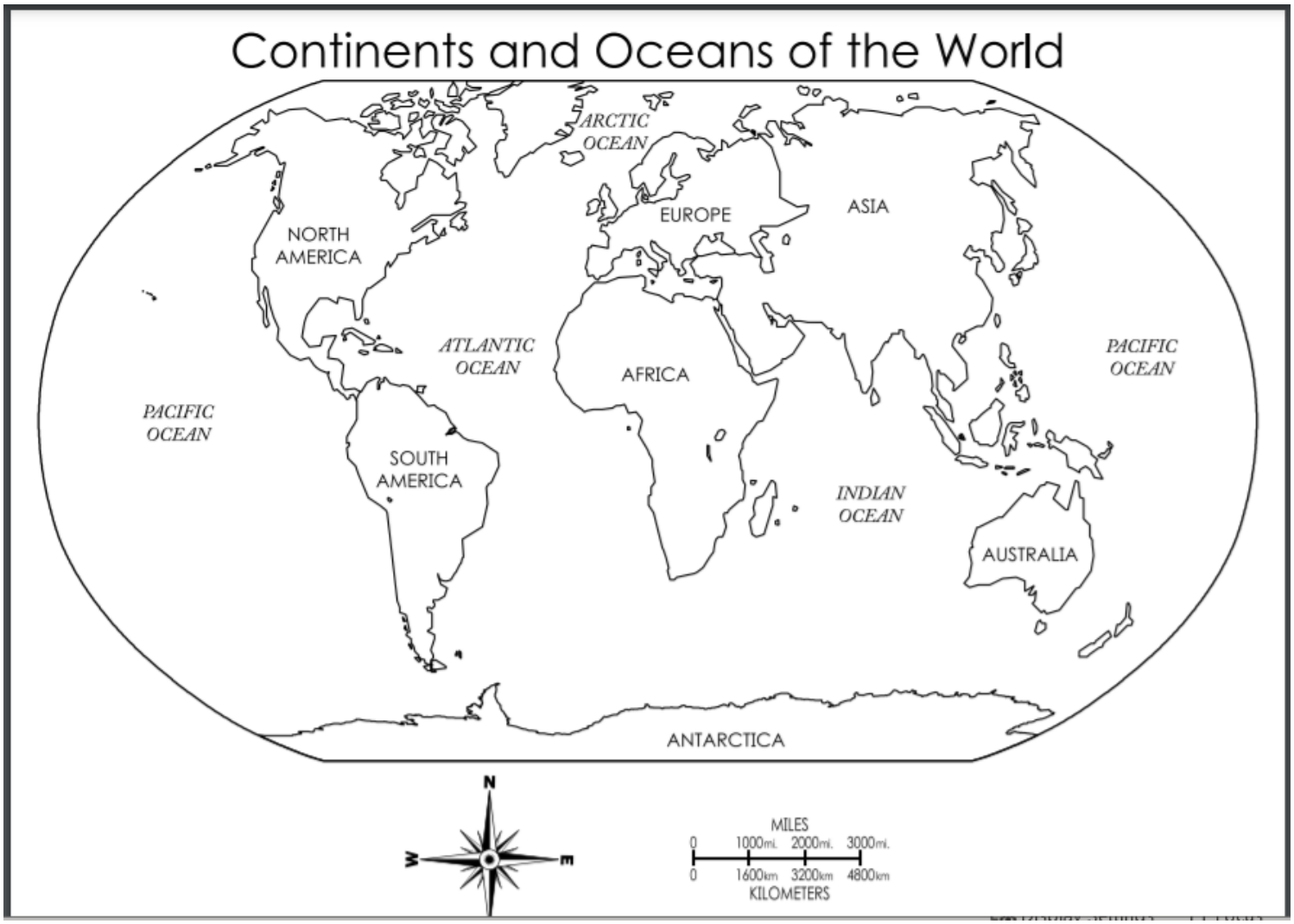

Color the Continents!
North America: Green
South America: Red
Europe: Pink
Africa: Yellow
Asia: Orange
Australia: Purple

1) Which continent is the biggest?
   _____
2) Which continent is the smallest?
   _____
3) Which continent is South of North America? (Think: which continent is below North America?)
   _____

Solid, liquid, gas

Grade 2 Science Worksheet

Solids keep their shape.
Liquids take the shape of their container.
Gases spread out to fill the space they are in.

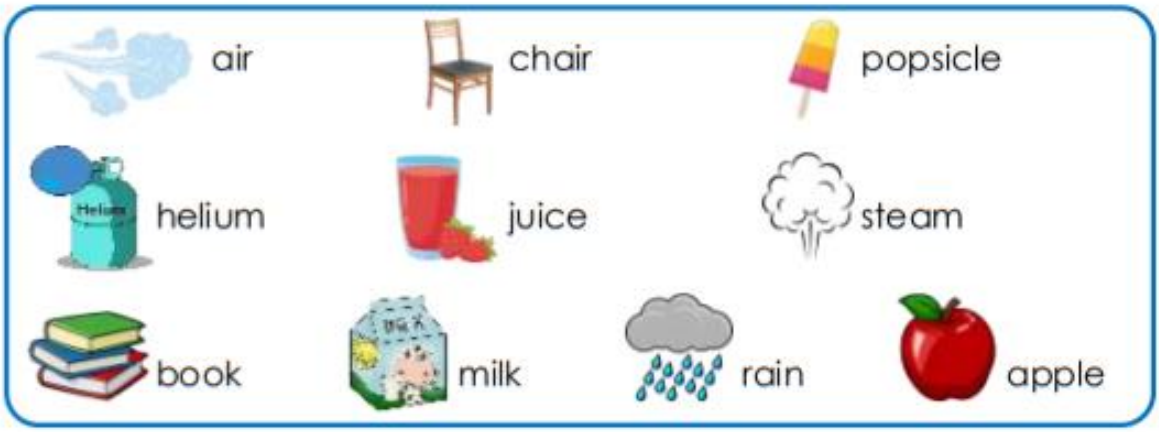

Write each item in the correct column.
Then write your own example of each.

solid	liquid	gas

© www.k5learning.com